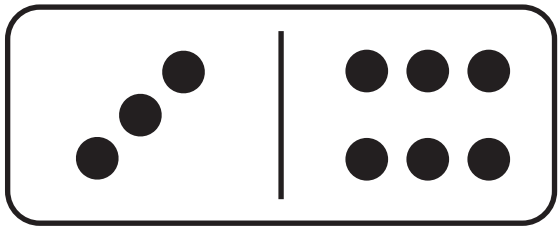

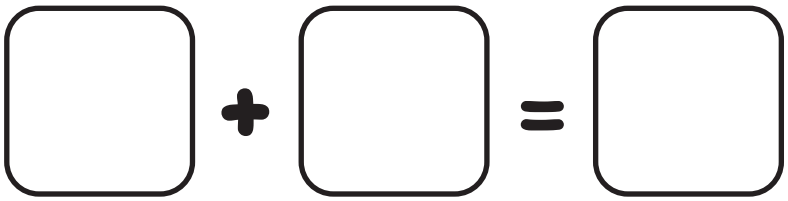

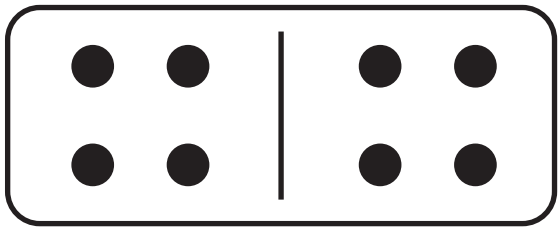

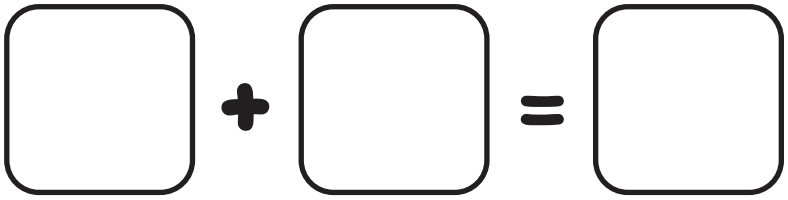

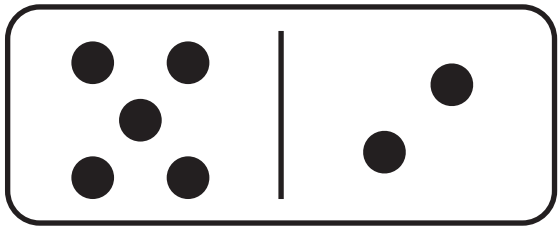

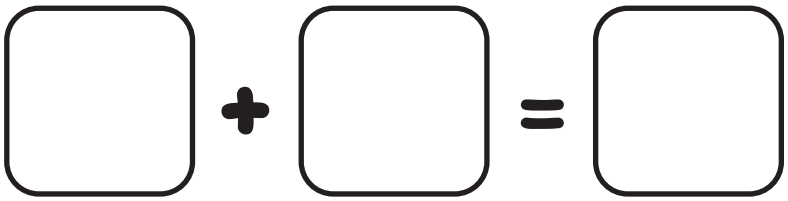

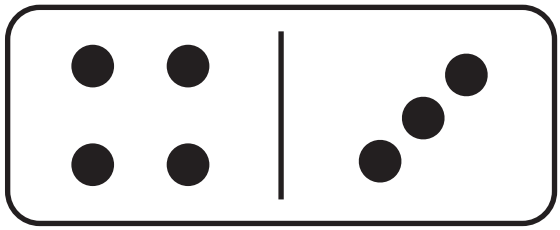

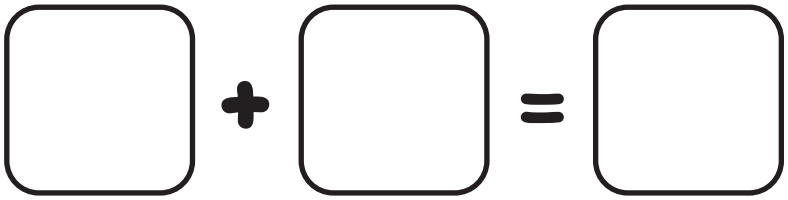

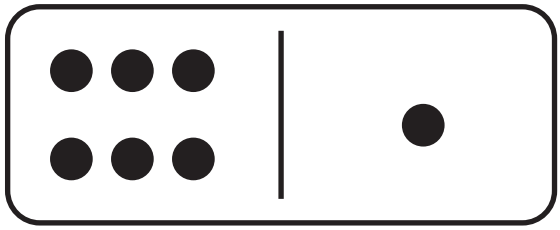

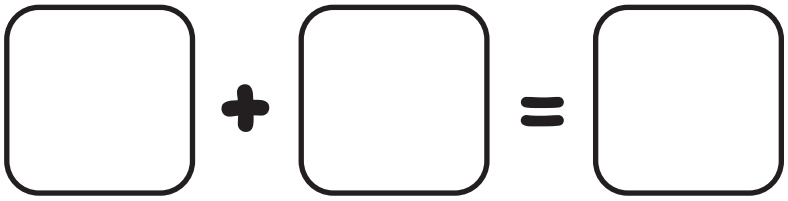

إبتسامة و أمل جميع الحقوق محفوظة©